ASSIGNMENT – 11

STD 1 **MATHEMATICS**

CHAPTER 8 **TIME**

BOOKWORK

1. Do Page no. 114, 116 and 117 of your Mathematics Textbook.
2. Do Page no. 63, 64, 65, 66, 67 and 68 of your Mathematics Workbook.

COPYWORK

1ST Page

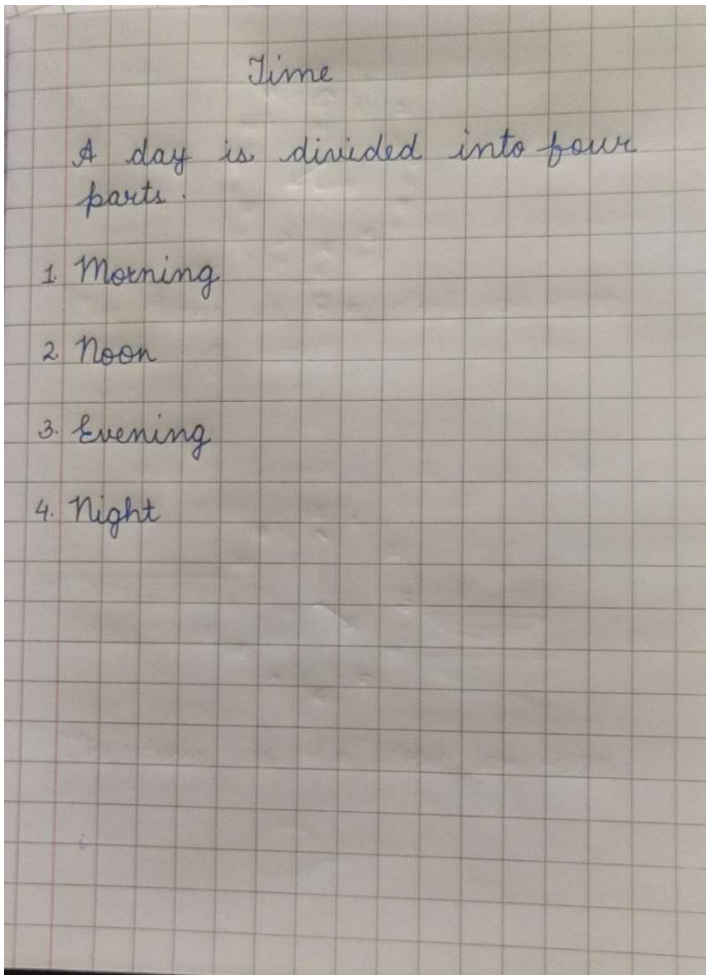

Time

A day is divided into four parts.

1. Morning
2. Noon
3. Evening
4. Night

2ND Page

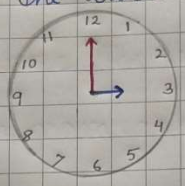

The clock

1. The long hand (red) is the minute hand.

2. The short hand (blue) is the hour hand.

3. The time on the clock is 3 o'clock or 3:00.

3RD Page

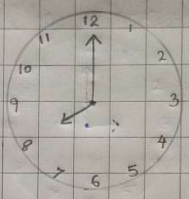

The time is 8 o' clock or 8:00.

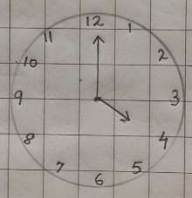

The time is 4 o' clock or 4:00.